Name: _____ Date: _____

Area Model of Multiplication

23 x 34=

	20	+	3
30	20 x 30 = 600		3 x 30 = 90
+			
4	20 x 4 = 80		3 x 4 = 12

600
90
80
+12
782

Directions: Use the example above to help you solve the problems below. Show your work and circle your final answer.

36 x 23 =

66 x 29 =

45 x 56 =

82 x 46 =

72 x 47 =

92 x 54 =

81 x 12 =

25 x 52 =