Name : Class :

FACTORS TREE

Complete these factors tree and mention the numbers as a product of its prime factors .
First problem has been completed as an example.

24

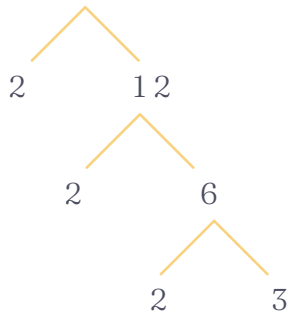

$24 = 2^3 . 3$

36

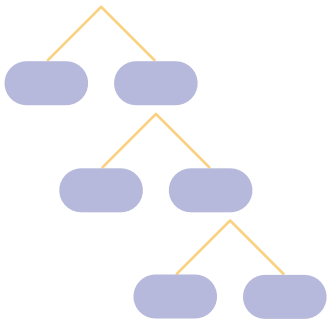

126

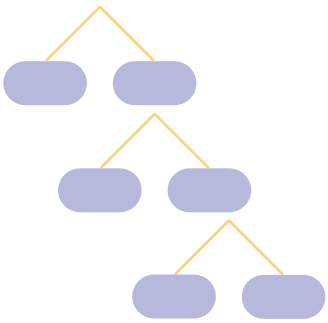

150

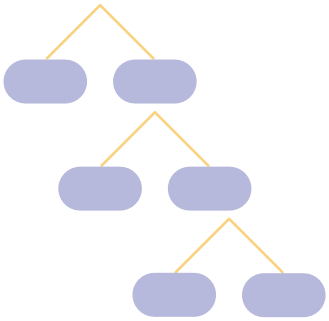

234

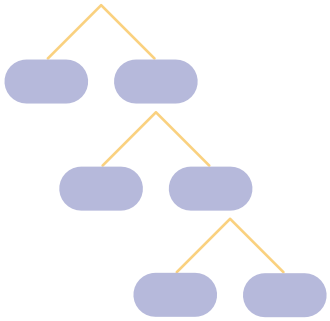

135

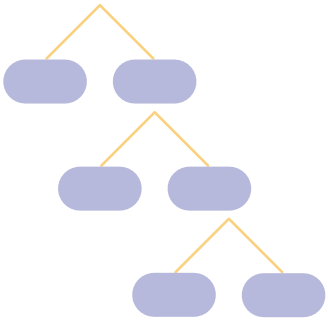

90

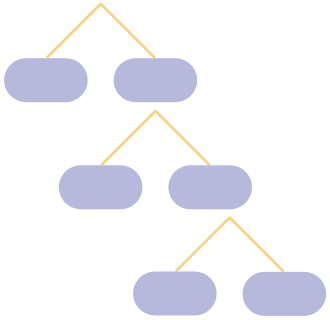

850

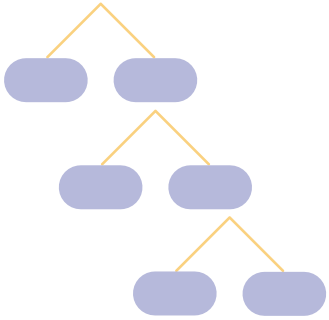

726

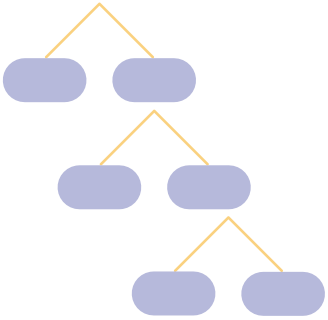