Name _____ Date _____

EASTER GRAPH

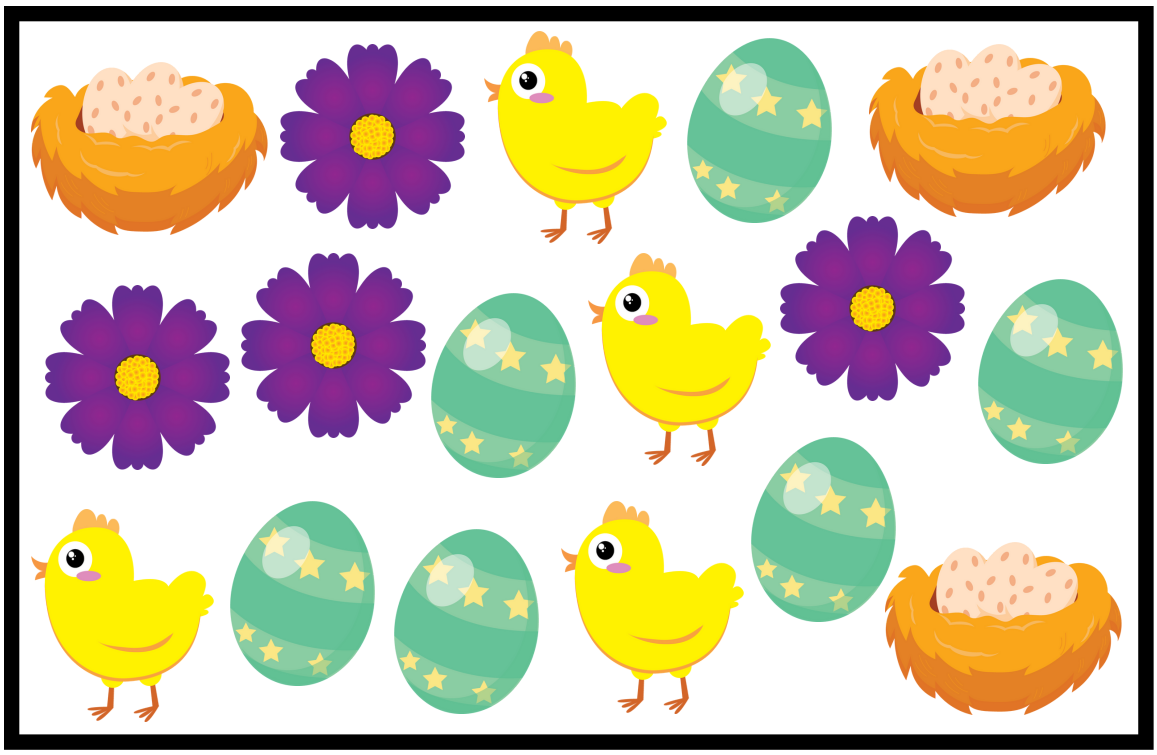

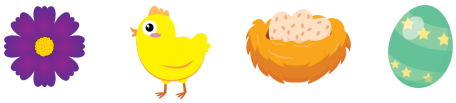

Find and graph the items listed. Then answer the questions below.

10				
9				
8				
7				
6				
5				
4				
3				
2				
1				

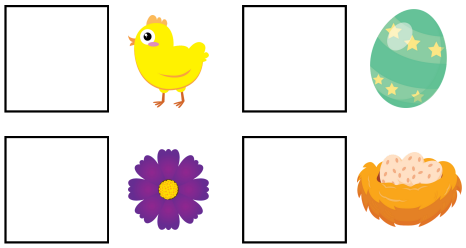

How many of each?

Which item did you find the most of?

_____

Which item did you find the least of?

_____

Name _____ Date _____

EASTER GRAPH

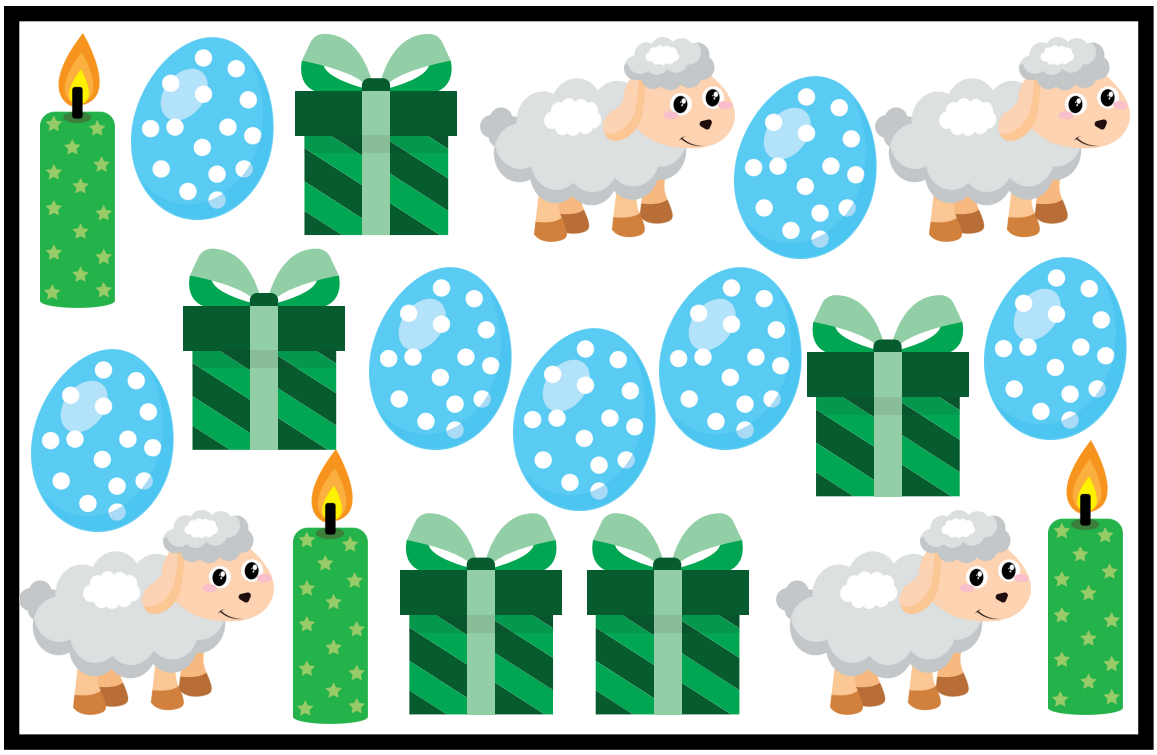

Find and graph the items listed. Then answer the questions below.

10				
9				
8				
7				
6				
5				
4				
3				
2				
1				

How many of each?

Which item did you find the most of?

_____

Which item did you find the least of?

_____

Name _____ Date _____

EASTER GRAPH

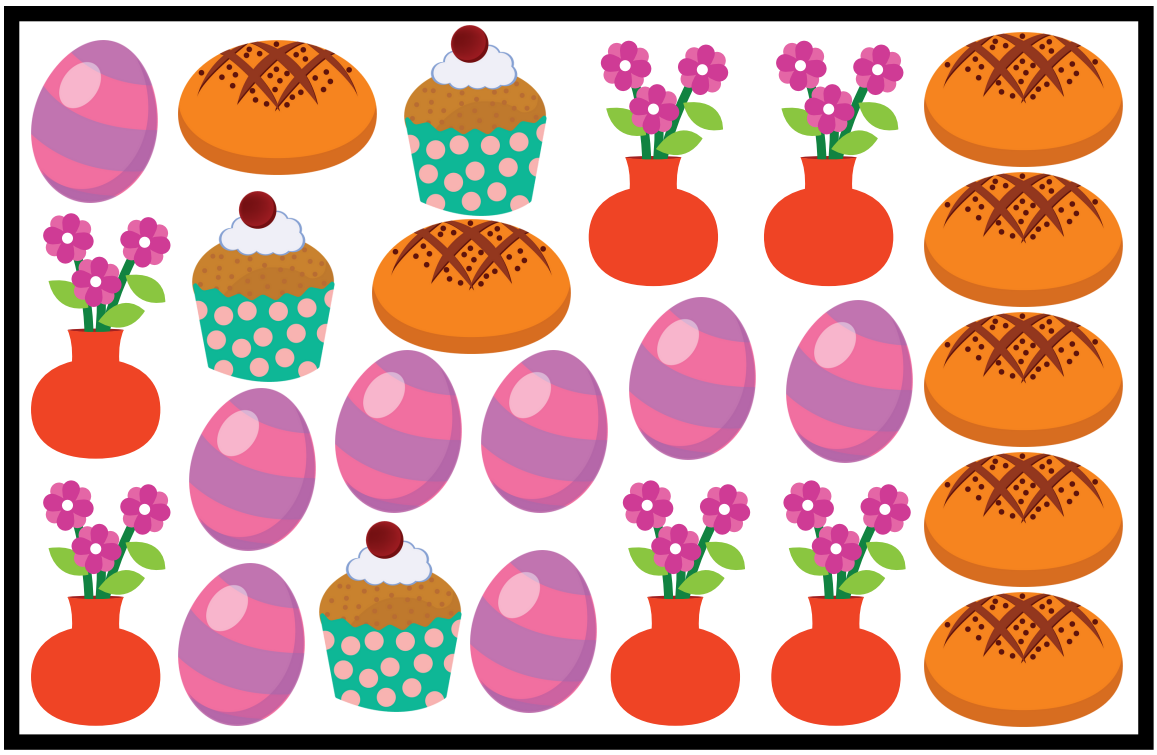

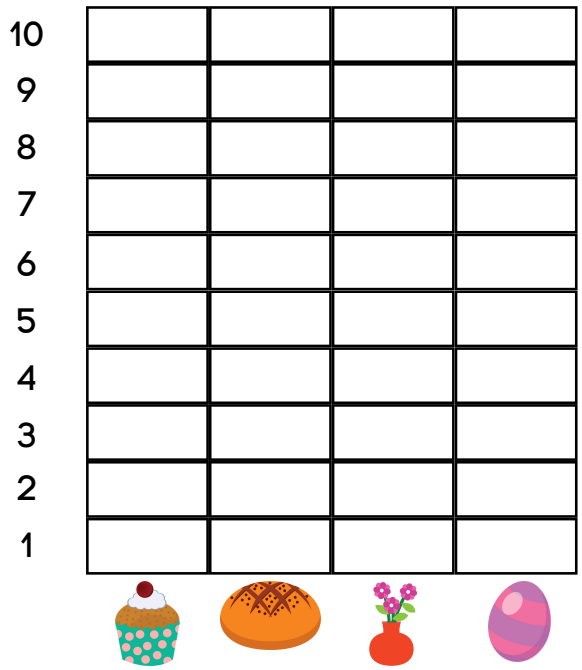

Find and graph the items listed. Then answer the questions below.

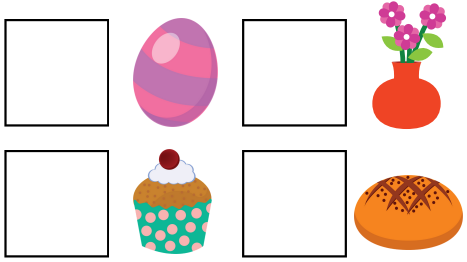

How many of each?

Which item did you find the most of?

_____

Which item did you find the least of?

_____

Name _____ Date _____

EASTER GRAPH

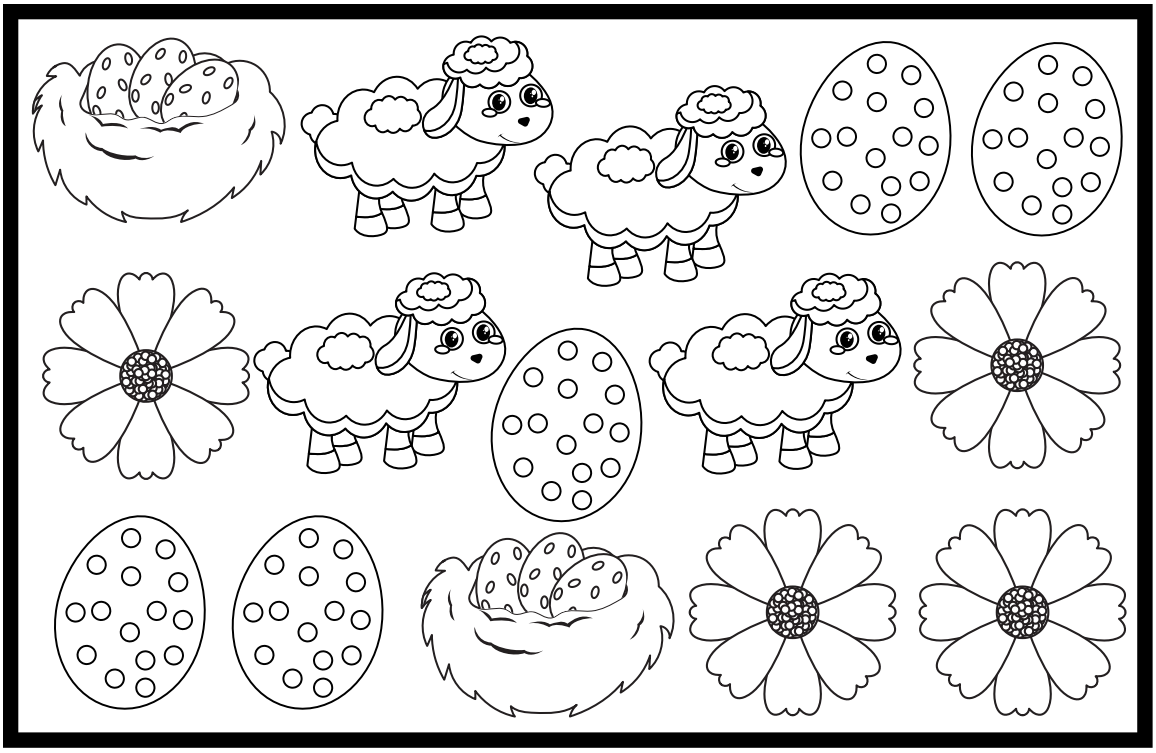

Find and graph the items listed. Then answer the questions below.

10				
9				
8				
7				
6				
5				
4				
3				
2				
1				

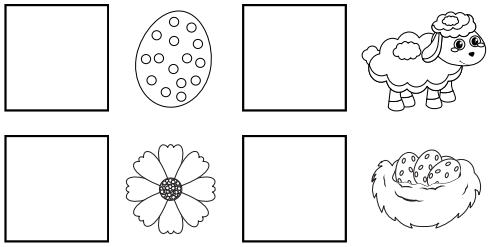

How many of each?

Which item did you find the most of?

_____

Which item did you find the least of?

_____